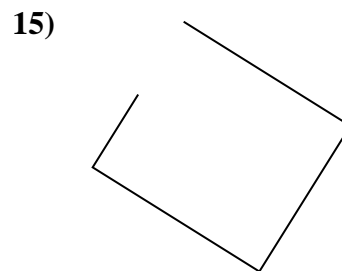
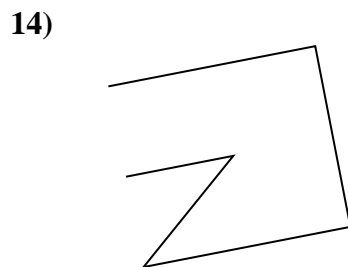

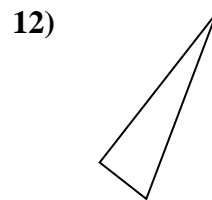
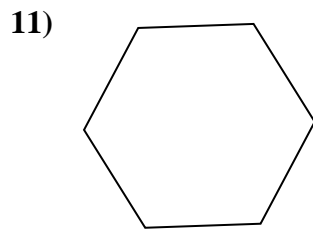
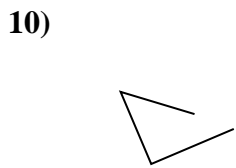
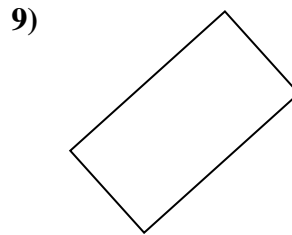
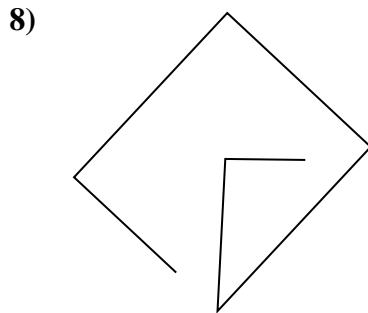

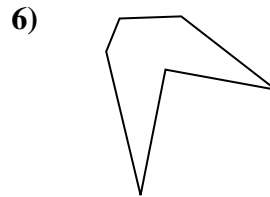
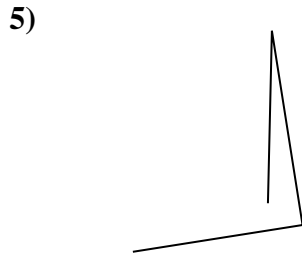
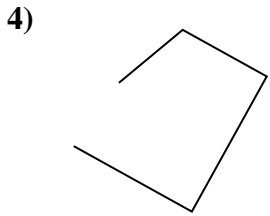
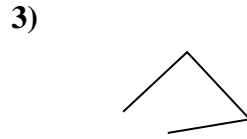
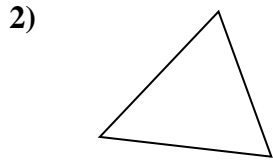





Déterminez si la figure montrée est un 'Triangle', 'Carrée', 'Rectangle', 'Hexagone' or 'Autre'.

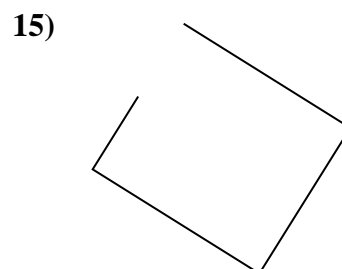
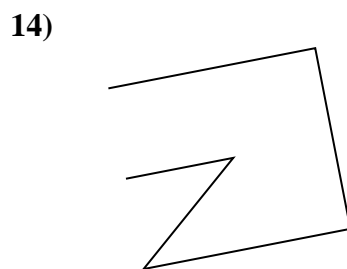

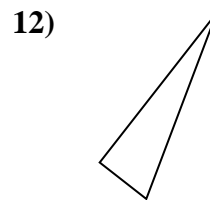
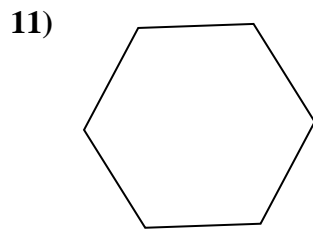
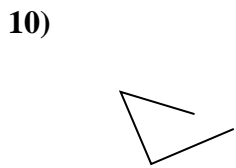
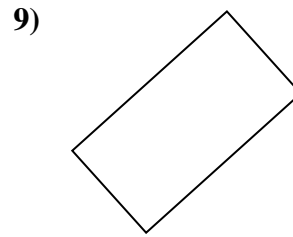
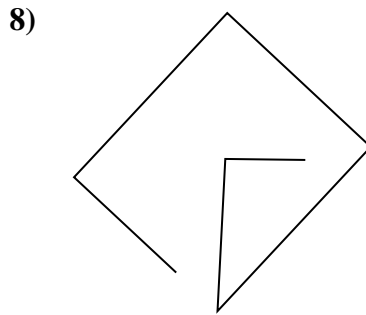

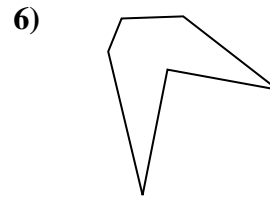
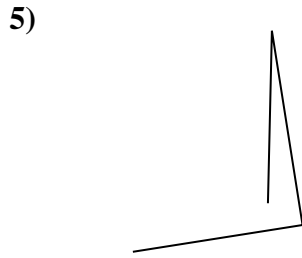
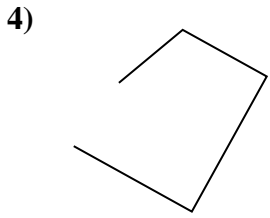
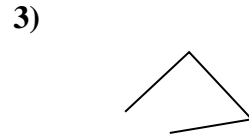
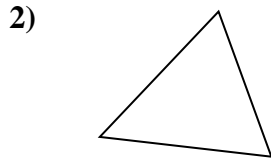

Réponses



- 1. _____
- 2. _____
- 3. _____
- 4. _____
- 5. _____
- 6. _____
- 7. _____
- 8. _____
- 9. _____
- 10. _____
- 11. _____
- 12. _____
- 13. _____
- 14. _____
- 15. _____



Déterminez si la figure montrée est un 'Triangle', 'Carrée', 'Rectangle', 'Hexagone' or 'Autre'.



Réponses

1. Hexagone

2. triangle

3. Autre

4. Autre

5. Autre

6. Hexagone

7. Autre

8. Autre

9. rectangle

10. Autre

11. Hexagone

12. triangle

13. rectangle

14. Autre

15. Autre