Transcription en Multiplication

Nom:

Exprimez chaque groupes d'objets en multiplication.

Ex)

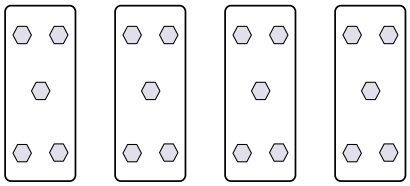

1)

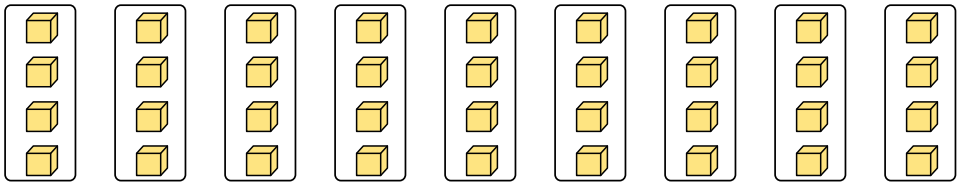

2)

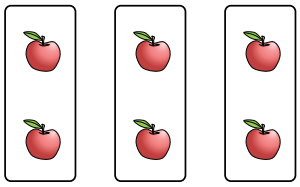

3)

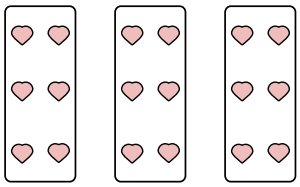

4)

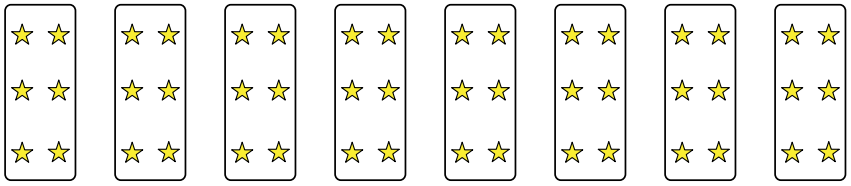

5)

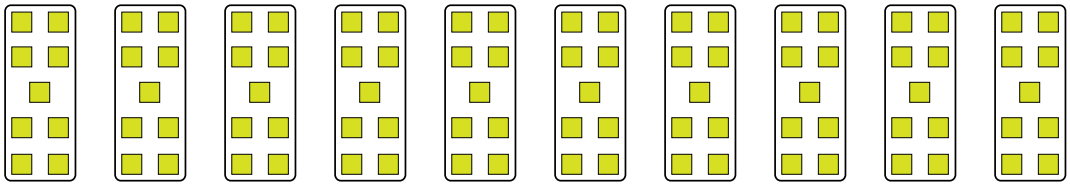

6)

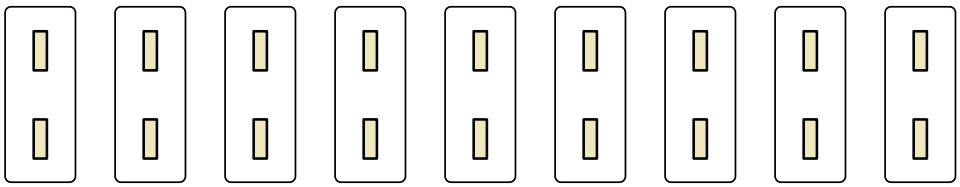

7)

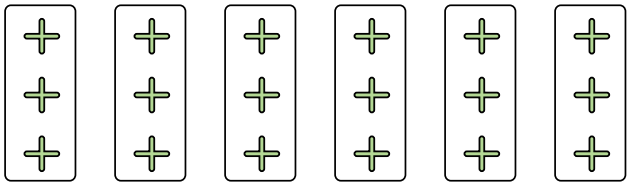

8)

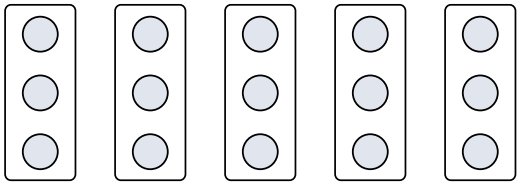

Réponses

Ex. 4×5=20

1. _____
2. _____
3. _____
4. _____
5. _____
6. _____
7. _____
8. _____

1-8	88	75	63	50	38	25	13	0

Transcription en Multiplication Nom: **Clé**

Exprimez chaque groupes d'objets en multiplication.

Ex)

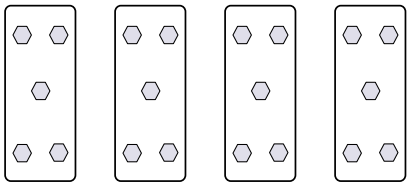

1)

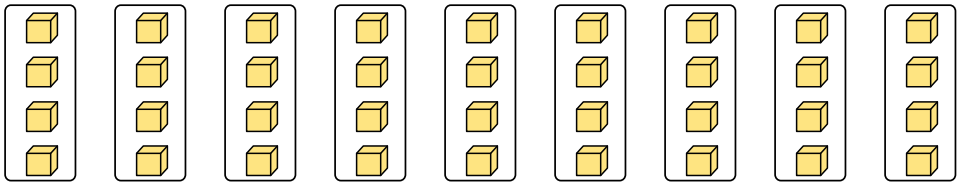

2)

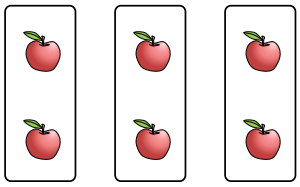

3)

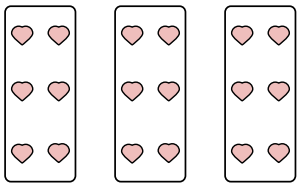

4)

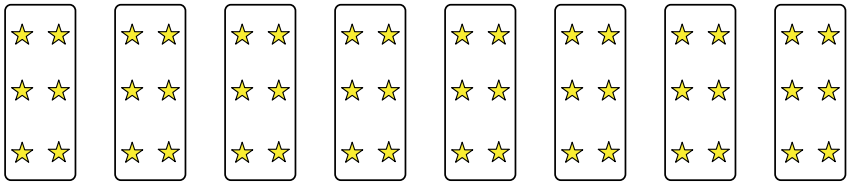

5)

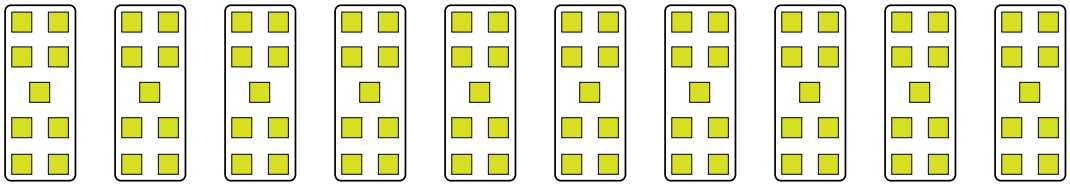

6)

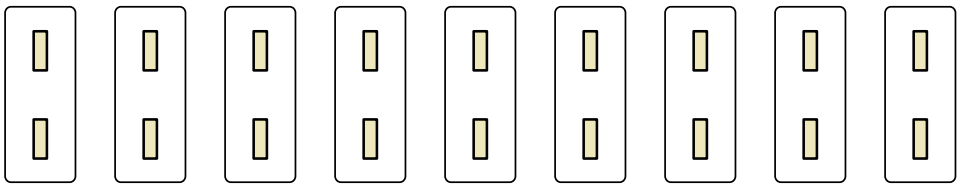

7)

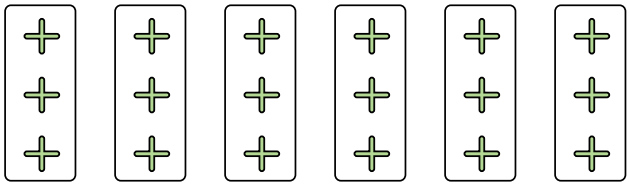

8)

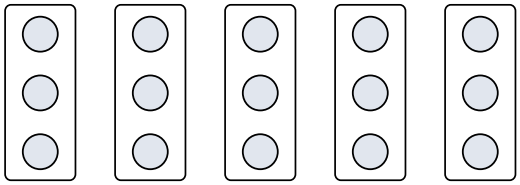

Réponses

Ex. 4×5=20

1. 9×4=36
2. 3×2=6
3. 3×6=18
4. 8×6=48
5. 10×9=90
6. 9×2=18
7. 6×3=18
8. 5×3=15

1-8	88	75	63	50	38	25	13	0