Comparer la Longueur de barres

Nom:

Classez les barres de la plus petite à la plus grande.

1)

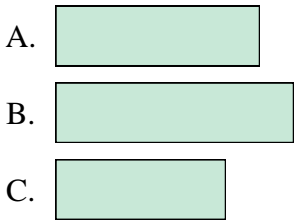

2)

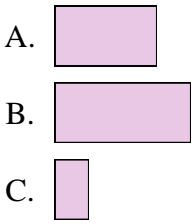

3)

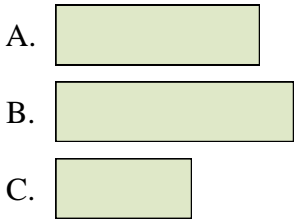

4)

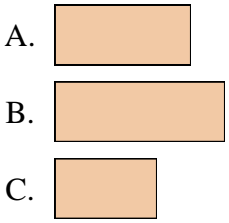

5)

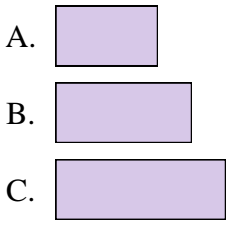

6)

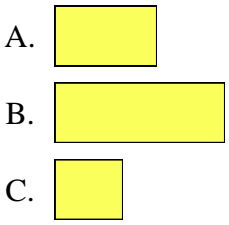

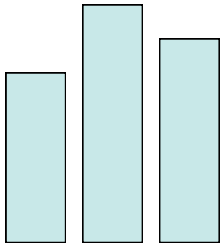

7) A. B. C.

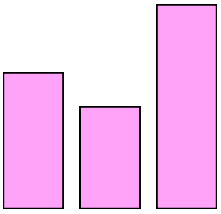

8) A. B. C.

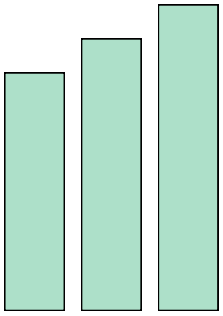

9) A. B. C.

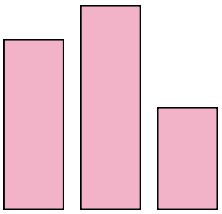

10) A. B. C.

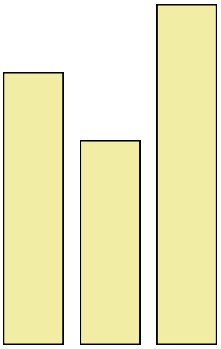

11) A. B. C.

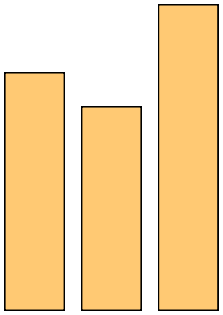

12) A. B. C.

Réponses

1. _____
2. _____
3. _____
4. _____
5. _____
6. _____
7. _____
8. _____
9. _____
10. _____
11. _____
12. _____

1-10	92	83	75	67	58	50	42	33	25	17
11-12	8	0								

Comparer la Longueur de barres

Nom: **Clé**

Classez les barres de la plus petite à la plus grande.

1)

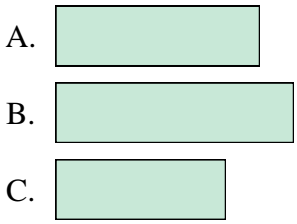

2)

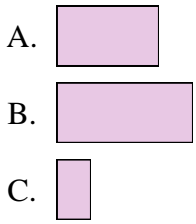

3)

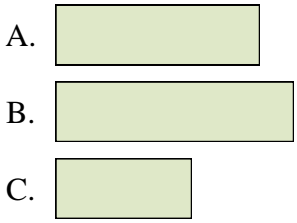

4)

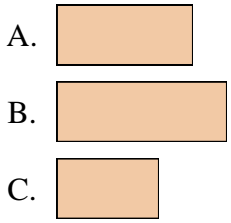

5)

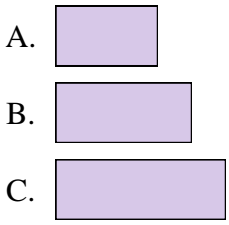

6)

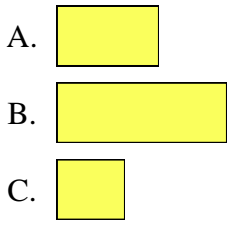

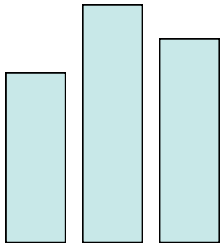

7) A. B. C.

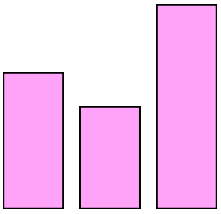

8) A. B. C.

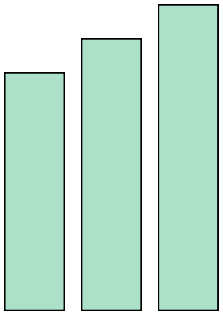

9) A. B. C.

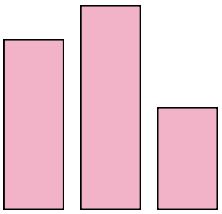

10) A. B. C.

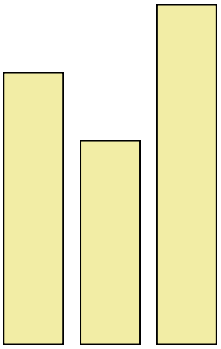

11) A. B. C.

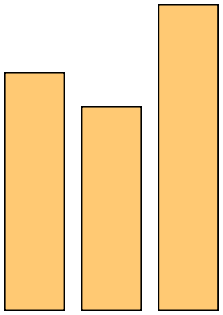

12) A. B. C.

Réponses

1. **C, A, B**
2. **C, A, B**
3. **C, A, B**
4. **C, A, B**
5. **A, B, C**
6. **C, A, B**
7. **A, C, B**
8. **B, A, C**
9. **A, B, C**
10. **C, A, B**
11. **B, A, C**
12. **B, A, C**

1-10	92	83	75	67	58	50	42	33	25	17
11-12	8	0								