Compter des Figures

Nom:

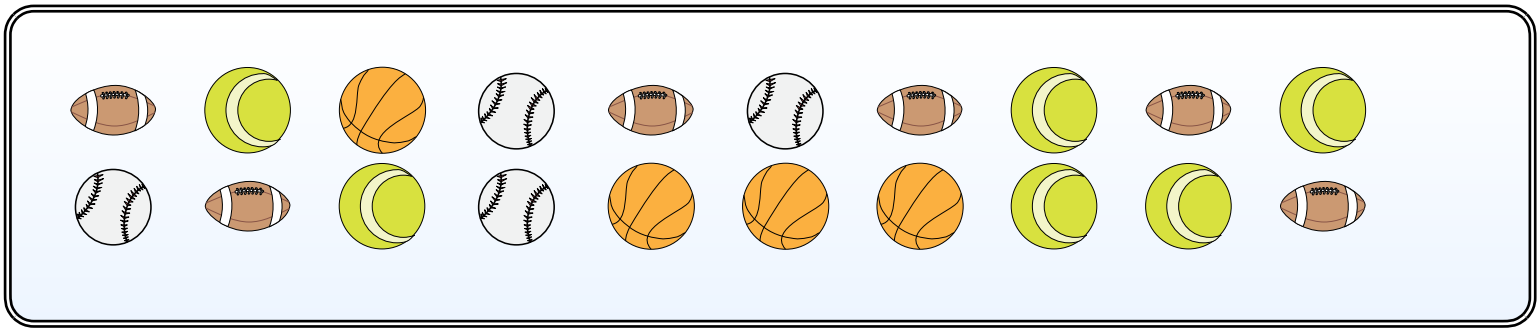

Comptez le nombre de figure de chaque boîte.

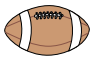 = 6

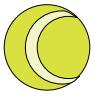 = _____

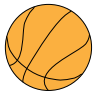 = _____

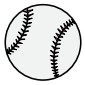 = _____

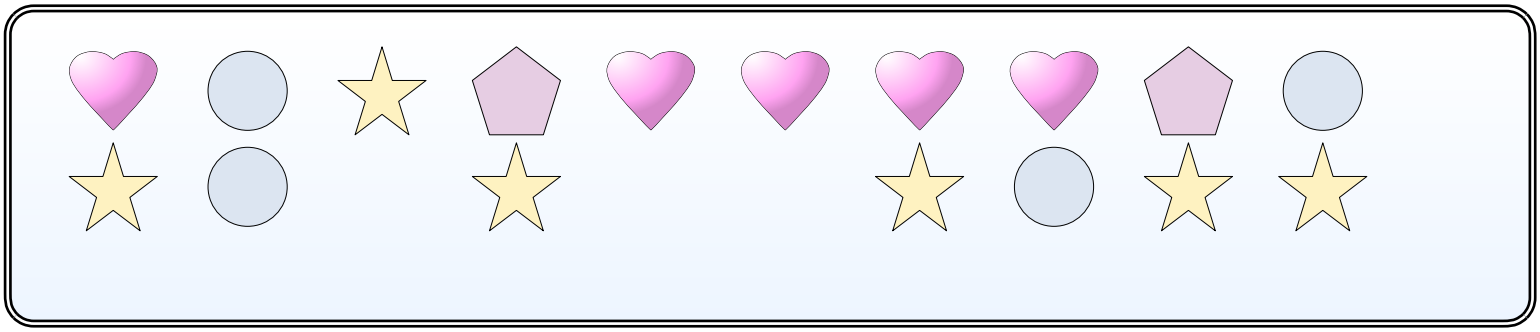

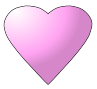 = _____

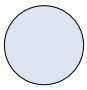 = _____

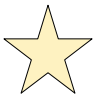 = _____

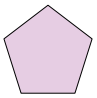 = _____

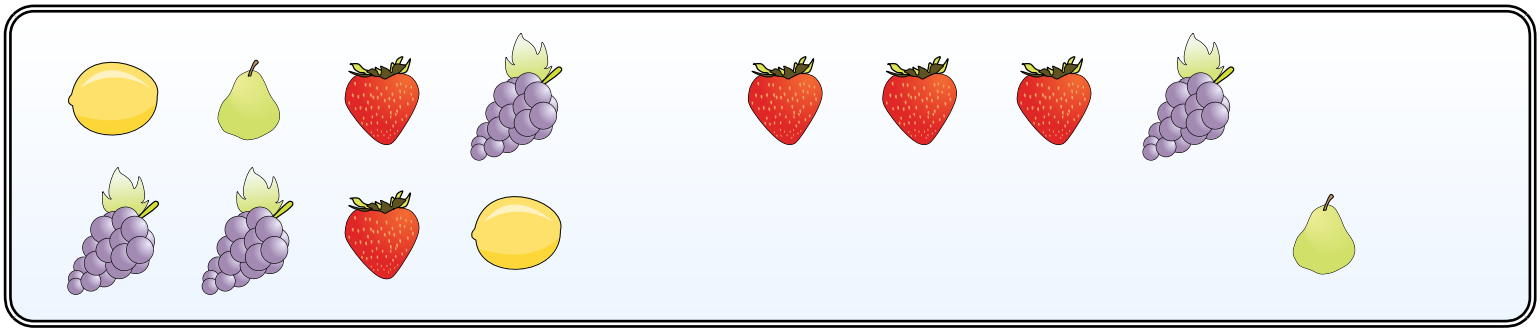

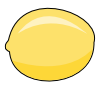 = _____

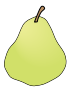 = _____

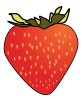 = _____

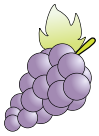 = _____

1-10	91	82	73	64	55	45	36	27	18	9
11	0									

Compter des Figures

Nom: **Clé**

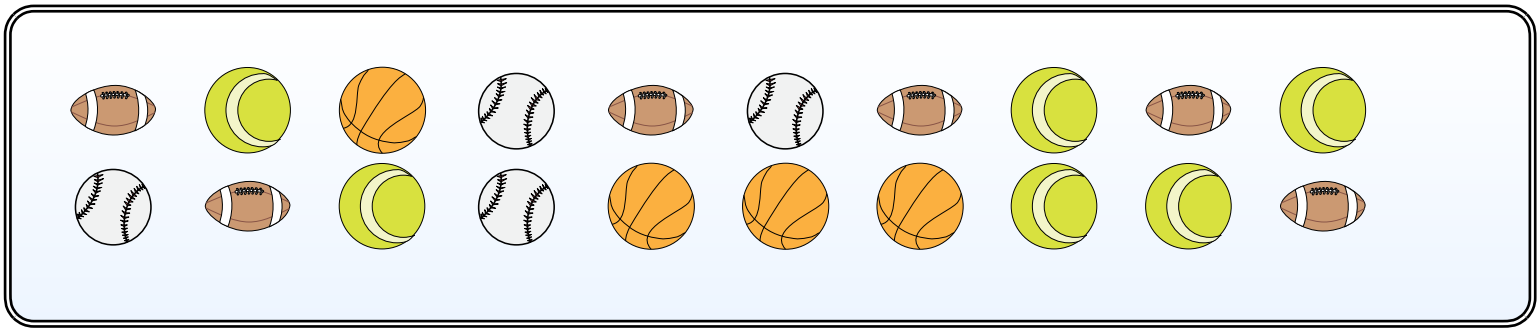

Comptez le nombre de figure de chaque boîte.

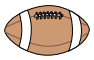 = 6

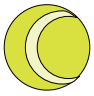 = 6

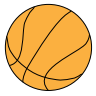 = 4

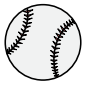 = 4

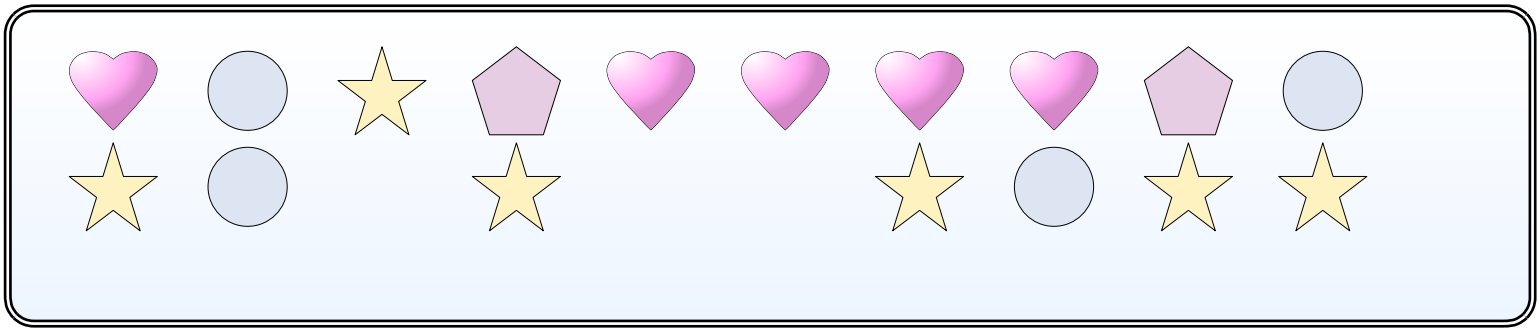

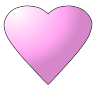 = 5

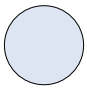 = 4

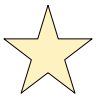 = 6

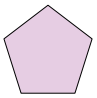 = 2

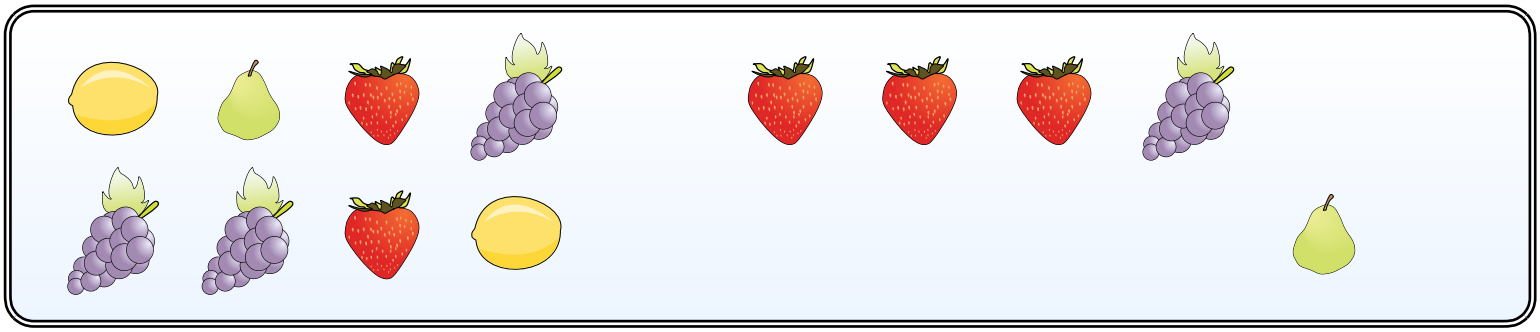

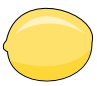 = 2

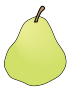 = 2

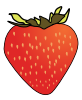 = 5

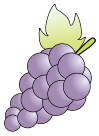 = 4

1-10	91	82	73	64	55	45	36	27	18	9
11	0									