Compter les Objets Nom:

Comptez la quantité de chaque objet présent.

1) 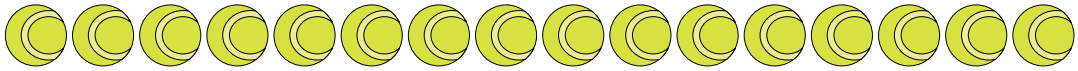

2) 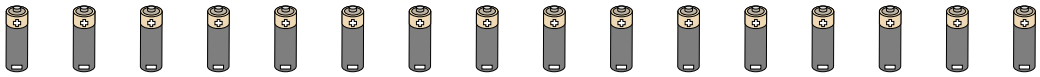

3) 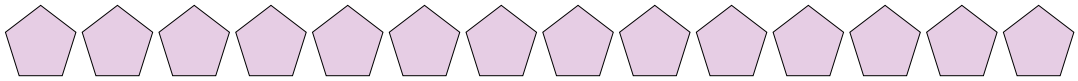

4) 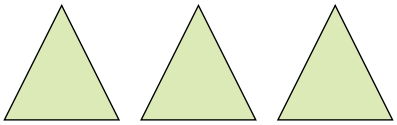

5) 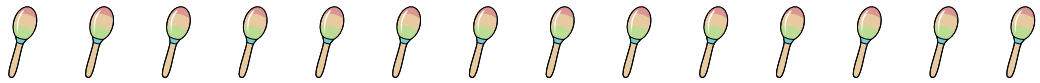

6) 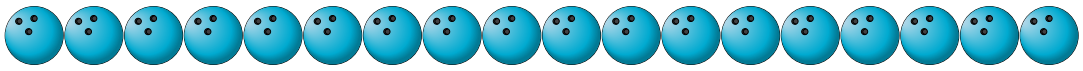

7) 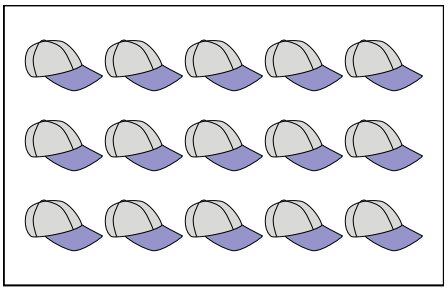

8) 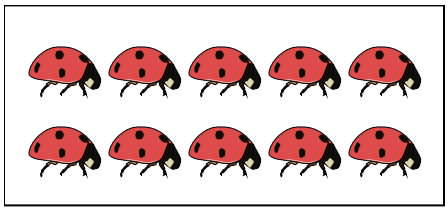

9) 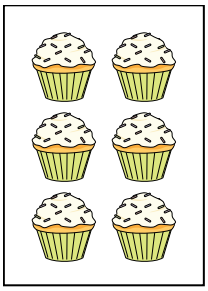

10) 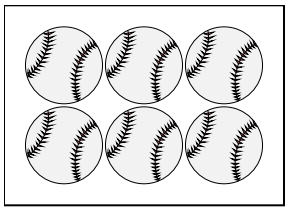

Réponses

1. _____
2. _____
3. _____
4. _____
5. _____
6. _____
7. _____
8. _____
9. _____
10. _____

1-10	90	80	70	60	50	40	30	20	10	0

Compter les Objets

Nom: **Clé**

Comptez la quantité de chaque objet présent.

1) 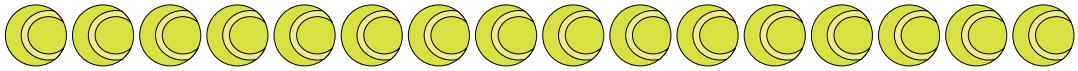

2) 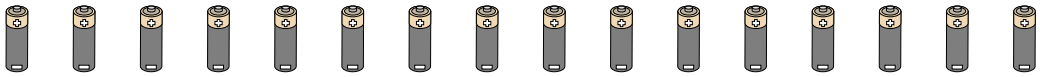

3) 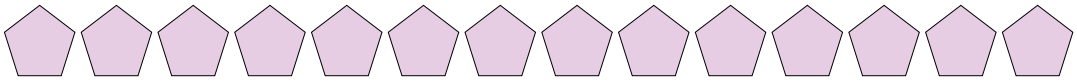

4) 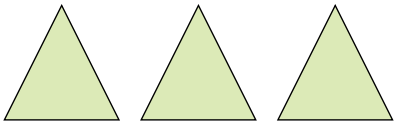

5) 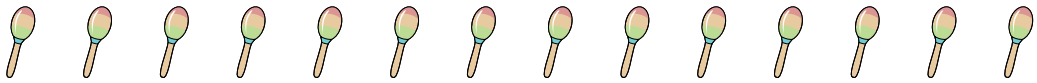

6) 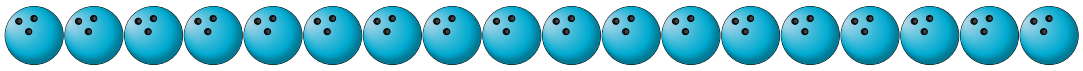

7) 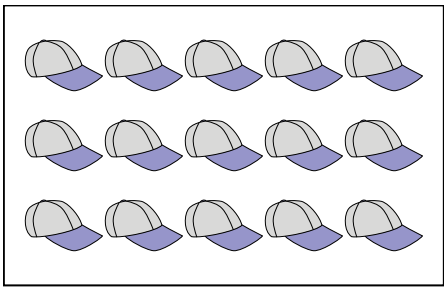

8) 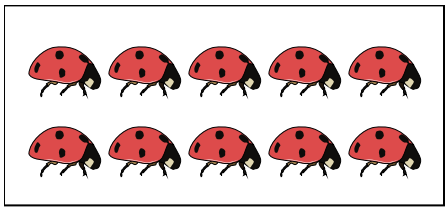

9) 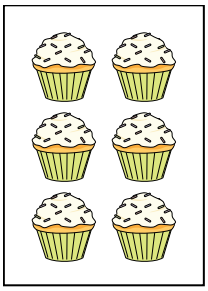

10) 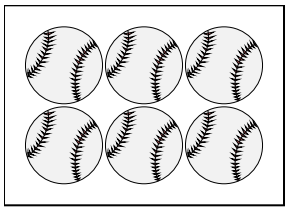

Réponses

1. **16**
2. **16**
3. **14**
4. **3**
5. **14**
6. **18**
7. **15**
8. **10**
9. **6**
10. **6**

1-10	90	80	70	60	50	40	30	20	10	0