Compter les Objets

Nom:

**Comptez la quantité de chaque objet présent.**

1) 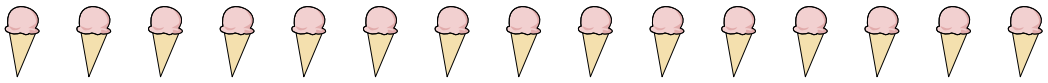

2) 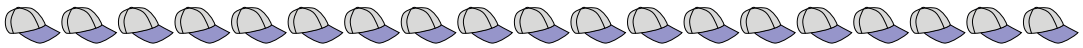

3) 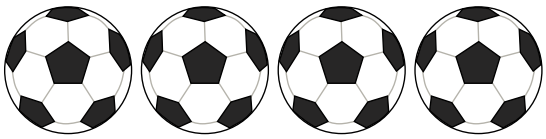

4) 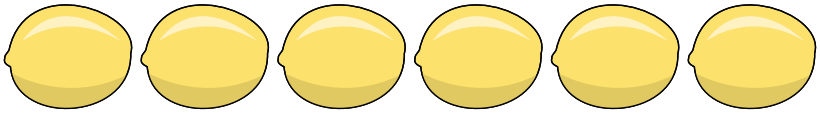

5) 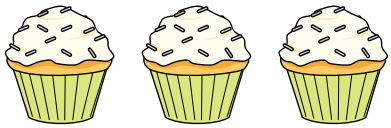

6) 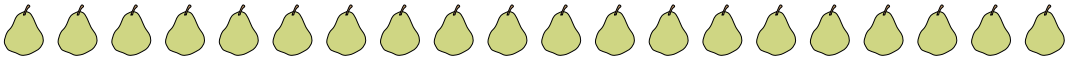

7) 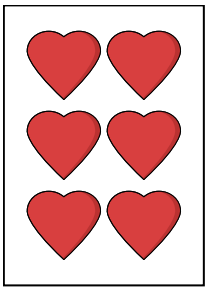

8) 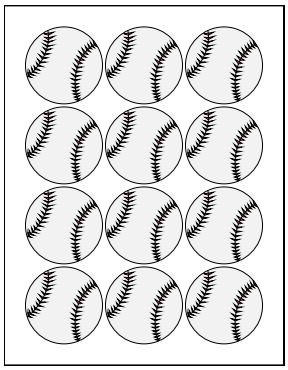

9) 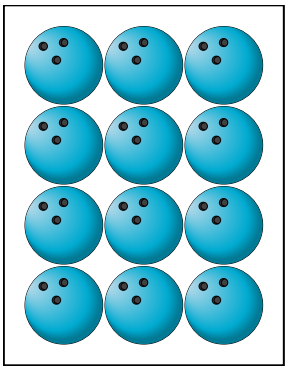

10) 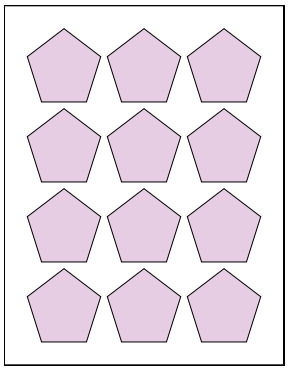

**Réponses**

1. _____
2. _____
3. _____
4. _____
5. _____
6. _____
7. _____
8. _____
9. _____
10. _____



| 1-10 | 90 | 80 | 70 | 60 | 50 | 40 | 30 | 20 | 10 | 0 |
|---|---|---|---|---|---|---|---|---|---|---|

Compter les Objets

Nom: **Clé**

**Comptez la quantité de chaque objet présent.**

1) 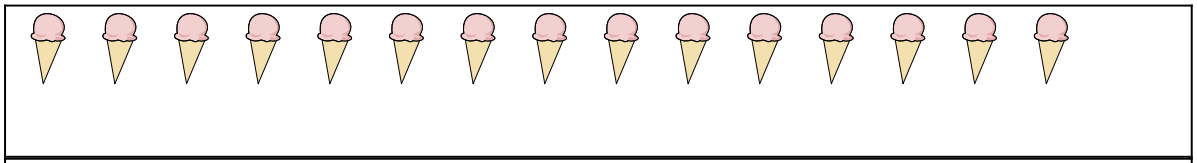

2) 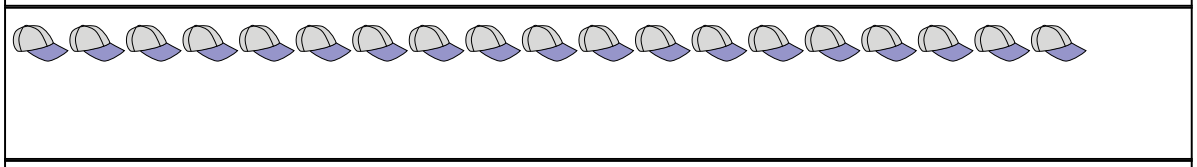

3) 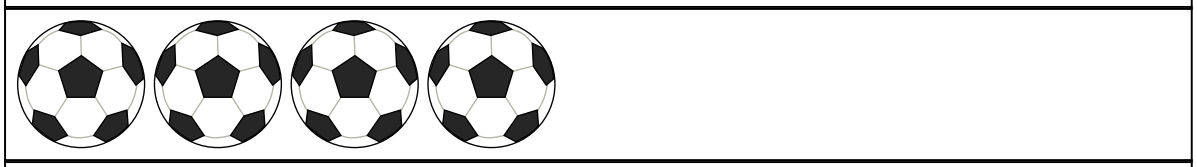

4) 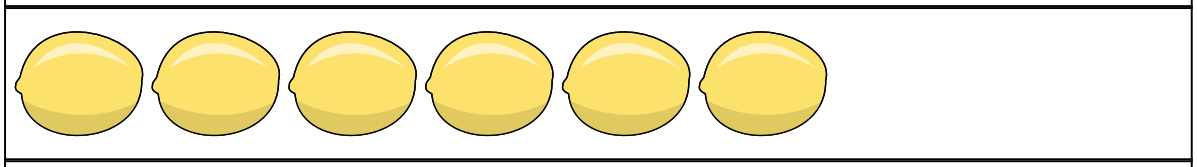

5) 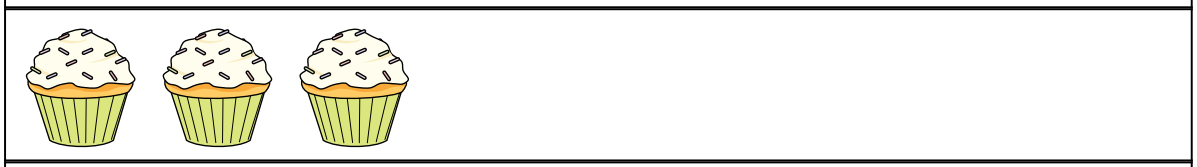

6) 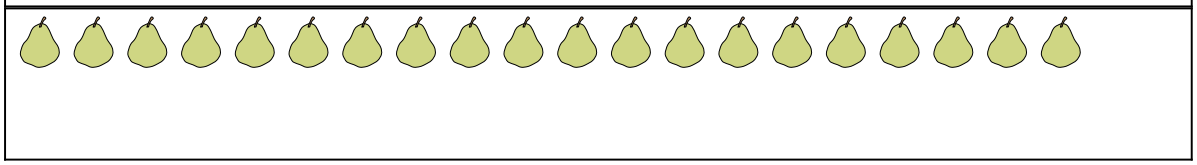

7) 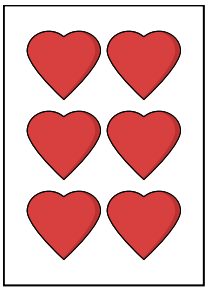

8) 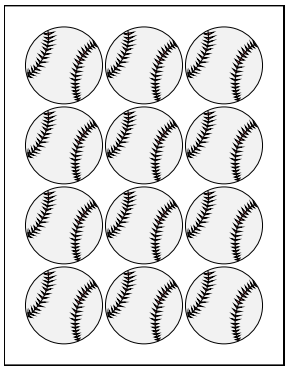

9) 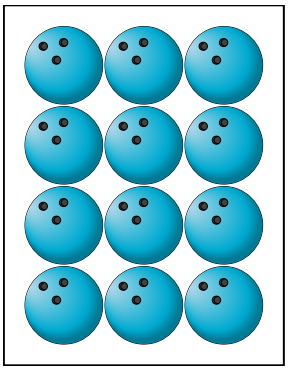

10) 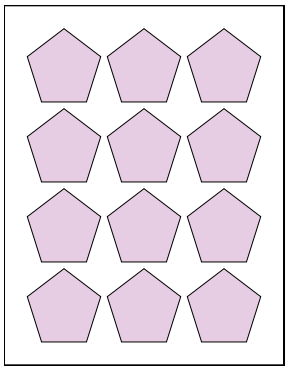

**Réponses**

1. 15
2. 19
3. 4
4. 6
5. 3
6. 20
7. 6
8. 12
9. 12
10. 12



| 1-10 | 90 | 80 | 70 | 60 | 50 | 40 | 30 | 20 | 10 | 0 |
|---|---|---|---|---|---|---|---|---|---|---|